Name_____

Candy Corn Graph

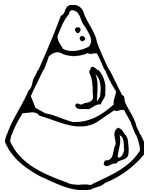

Brach's Flavors of Candy Corn- Regular, Caramel Apple and Caramel

9			
8			
7			
6			
5			
4			
3			
2			
1			
	Orange	Red	Brown

How many orange? 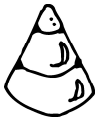

_____

How many red? 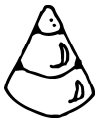

_____

How many brown? 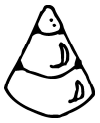

_____

Which is the most?

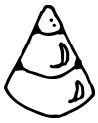
ORANGE

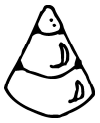
RED

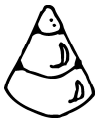
BROWN

Which is the least?

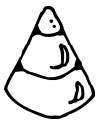
ORANGE

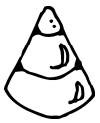
RED

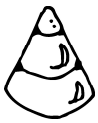
BROWN

© Shari Sloane 2007