Name_____

Candy Corn Graph

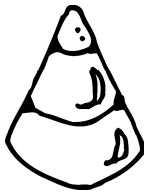

Brach's Flavors of Candy Corn- Regular, Chocolate Caramel and Caramel

9			
8			
7			
6			
5			
4			
3			
2			
1			
	Yellow	Brown	Orange

How many yellow? 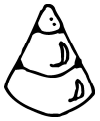

_____

How many brown? 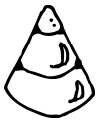

_____

How many orange? 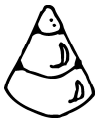

_____

Which is the most?

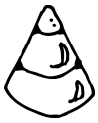
YELLOW

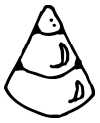
BROWN

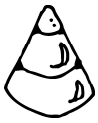
ORANGE

Which is the least?

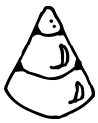
YELLOW

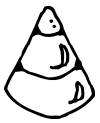
BROWN

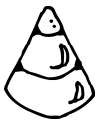
ORANGE

© Shari Sloane 2008