Name_____

Chocolate Candies Valentine Color Graph

10				
9				
8				
7				
6				
5				
4				
3				
2				
1				
	m red	m white	m Lt. Pink	m Dk. Pink

How many red?

_____

How many white?

_____

How many lt. pink?

_____

How many dk. pink?

_____

What color did you have the most?

_____

What color did you have the least?

_____

© Shari Sloane 2007